Name : _____ Score : _____

Teacher : _____ Date : _____

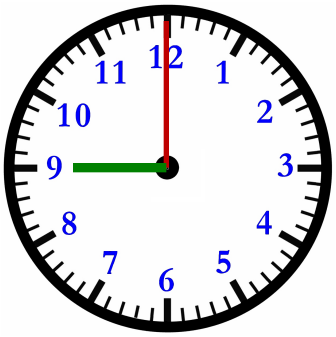

Clock A

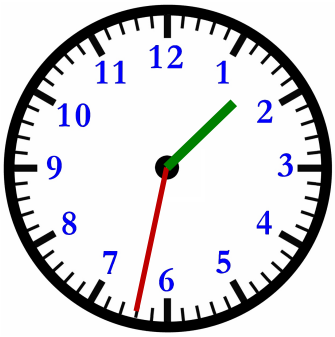

Clock B

What time is on Clock A ? _____

What time is on Clock B ? _____

How much time has elapsed between Clock A and B ? _____

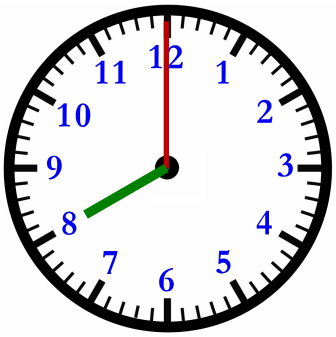

Clock A

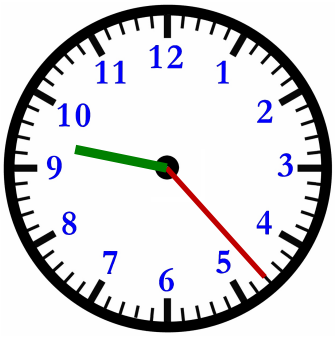

Clock B

What time is on Clock A ? _____

What time is on Clock B ? _____

How much time has elapsed between Clock A and B ? _____

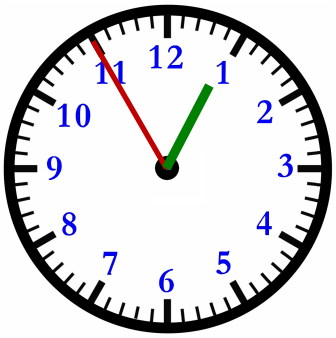

Clock A

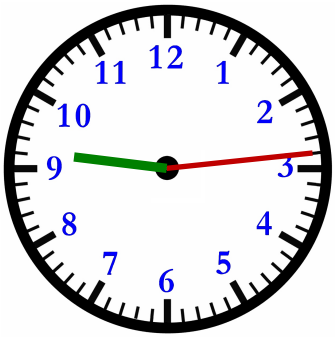

Clock B

What time is on Clock A ? _____

What time is on Clock B ? _____

How much time has elapsed between Clock A and B ? _____

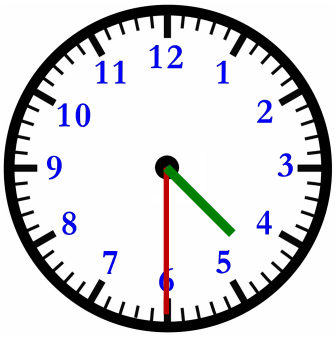

Clock A

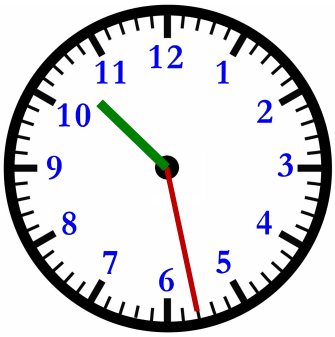

Clock B

What time is on Clock A ? _____

What time is on Clock B ? _____

How much time has elapsed between Clock A and B ? _____

Math-Aids.Com

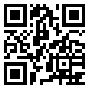

Name : _____ Score : _____

Teacher : _____ Date : _____

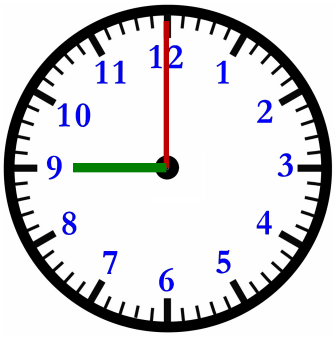

Clock A

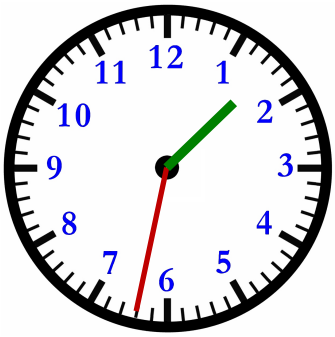

Clock B

What time is on Clock A ? 9:00

What time is on Clock B ? 1:32

How much time has elapsed between Clock A and B ? 4 hrs and 32 mins

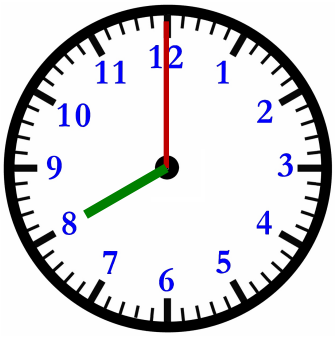

Clock A

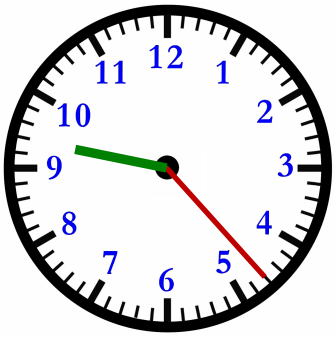

Clock B

What time is on Clock A ? 8:00

What time is on Clock B ? 9:23

How much time has elapsed between Clock A and B ? 1 hrs and 23 mins

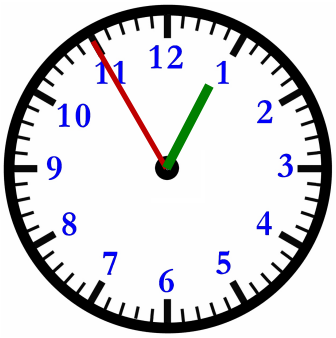

Clock A

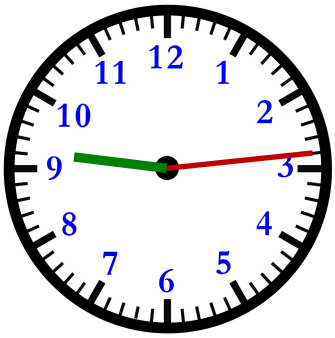

Clock B

What time is on Clock A ? 12:55

What time is on Clock B ? 9:14

How much time has elapsed between Clock A and B ? 8 hrs and 19 mins

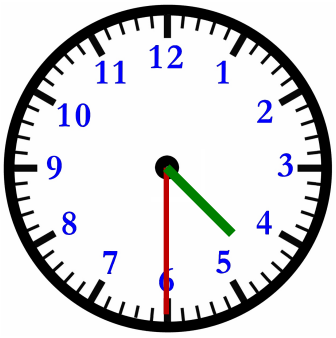

Clock A

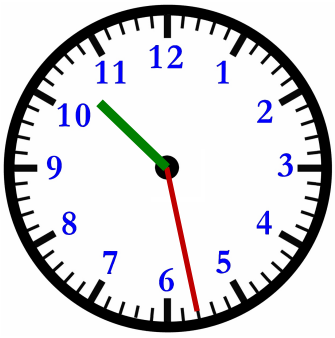

Clock B

What time is on Clock A ? 4:30

What time is on Clock B ? 10:28

How much time has elapsed between Clock A and B ? 5 hrs and 58 mins

Math-Aids.Com

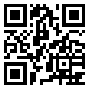