Name : _____ Score : _____

Teacher : _____ Date : _____

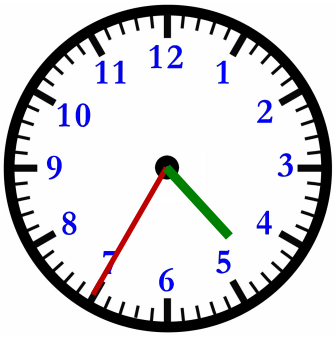

Clock A

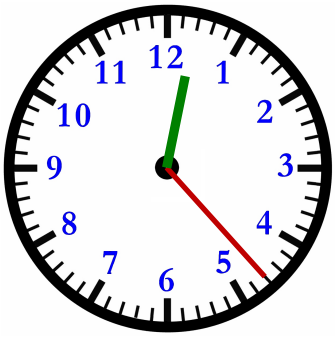

Clock B

What time is on Clock A ? _____

What time is on Clock B ? _____

How much time has elapsed between Clock A and B ? _____

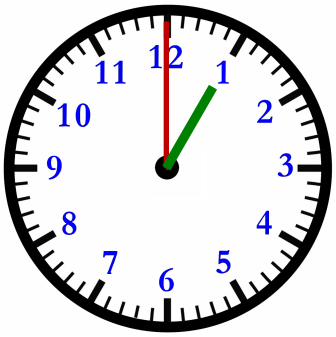

Clock A

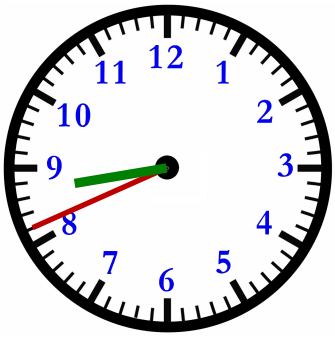

Clock B

What time is on Clock A ? _____

What time is on Clock B ? _____

How much time has elapsed between Clock A and B ? _____

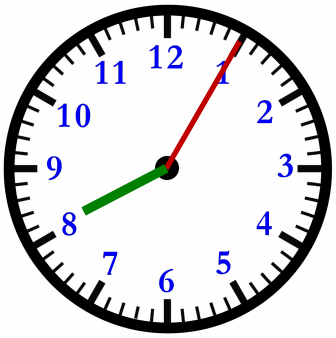

Clock A

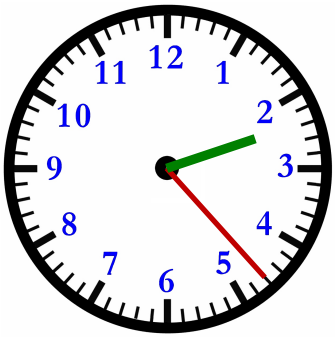

Clock B

What time is on Clock A ? _____

What time is on Clock B ? _____

How much time has elapsed between Clock A and B ? _____

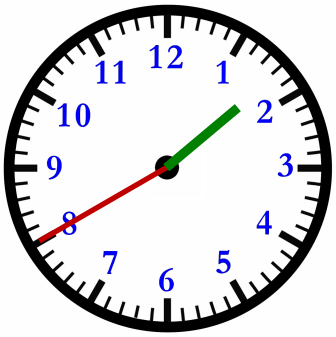

Clock A

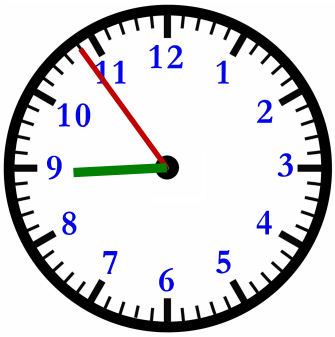

Clock B

What time is on Clock A ? _____

What time is on Clock B ? _____

How much time has elapsed between Clock A and B ? _____

Math-Aids.Com

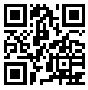

Name : _____ Score : _____

Teacher : _____ Date : _____

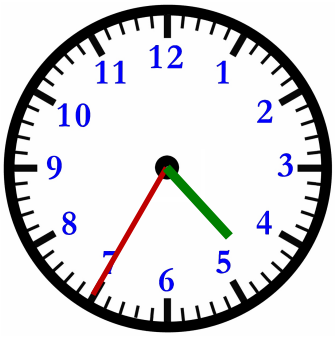

Clock A

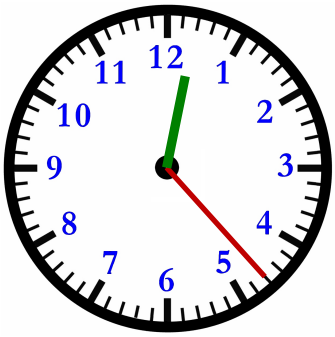

Clock B

What time is on Clock A ? 4:35

What time is on Clock B ? 12:23

How much time has elapsed between Clock A and B ? 7 hrs and 48 mins

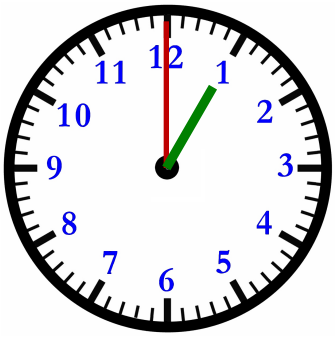

Clock A

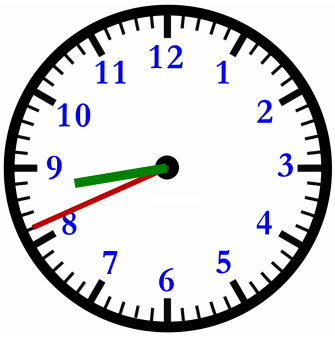

Clock B

What time is on Clock A ? 1:00

What time is on Clock B ? 8:41

How much time has elapsed between Clock A and B ? 7 hrs and 41 mins

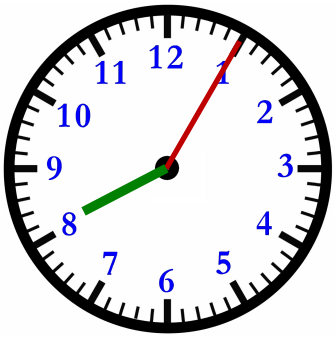

Clock A

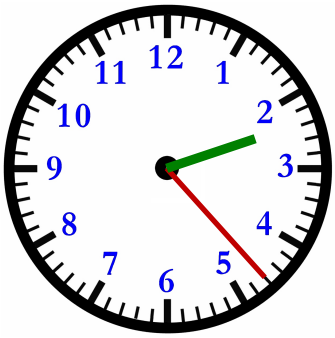

Clock B

What time is on Clock A ? 8:05

What time is on Clock B ? 2:23

How much time has elapsed between Clock A and B ? 6 hrs and 18 mins

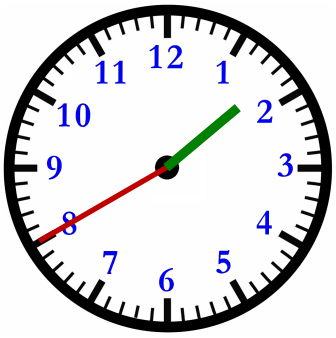

Clock A

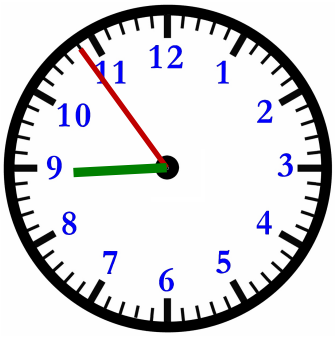

Clock B

What time is on Clock A ? 1:40

What time is on Clock B ? 8:54

How much time has elapsed between Clock A and B ? 7 hrs and 14 mins

Math-Aids.Com

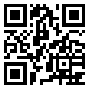